Name: _____ **Assignment 7-2**

1.

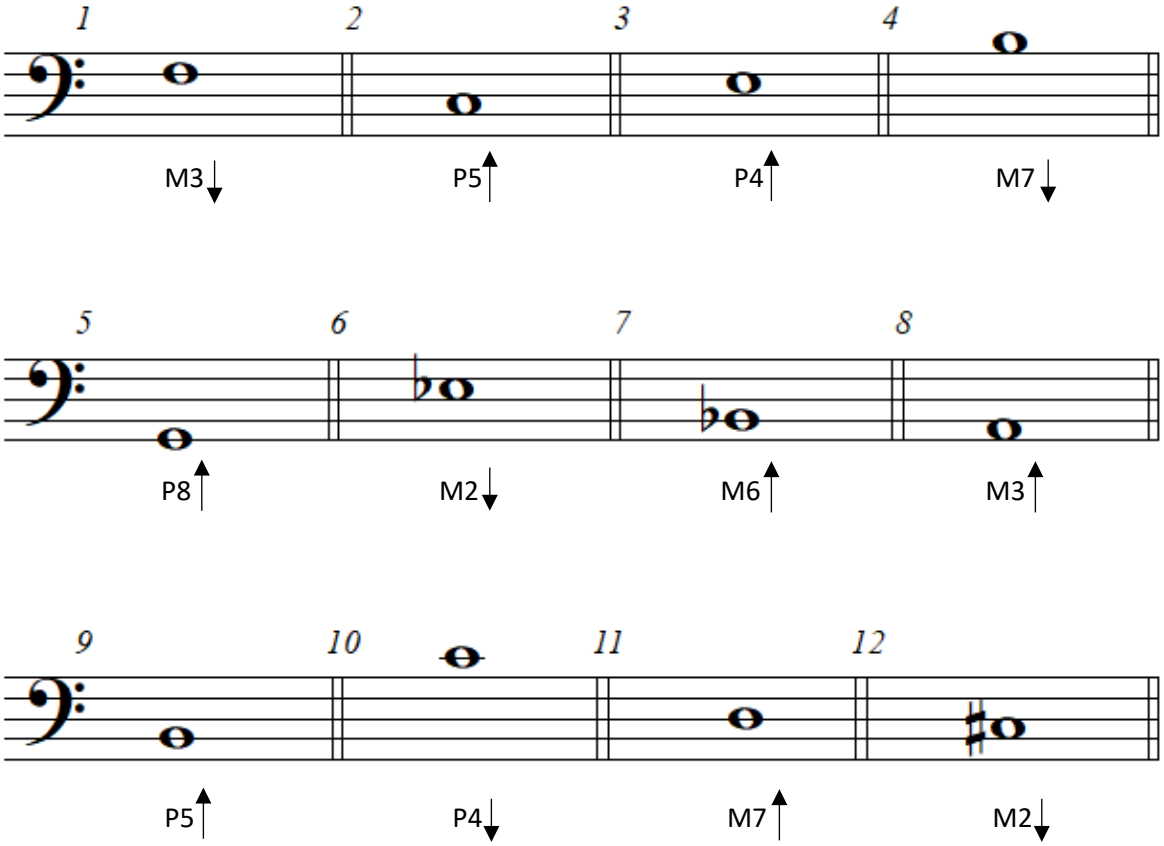

Write the following PRIMARY Intervals. *Note the bass clef.*

2. Write the number counting under the following rhythm. Speak the rhythm as you tap the macrobeat with your foot or hand.

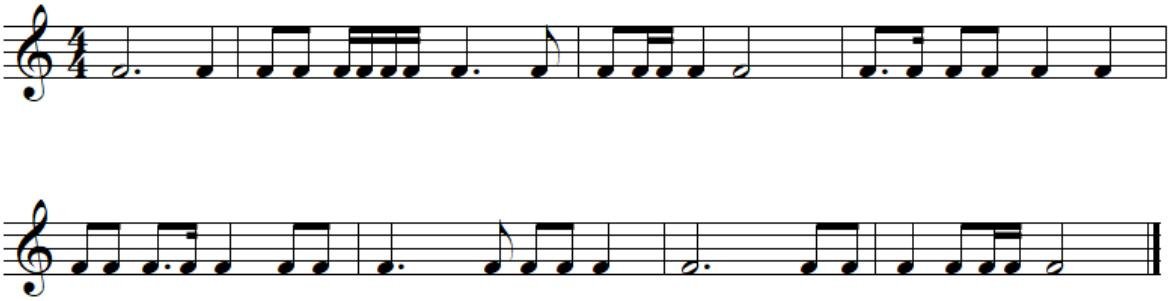

Rhythm continued; write numbers under the rhythm line and perform rhythm.

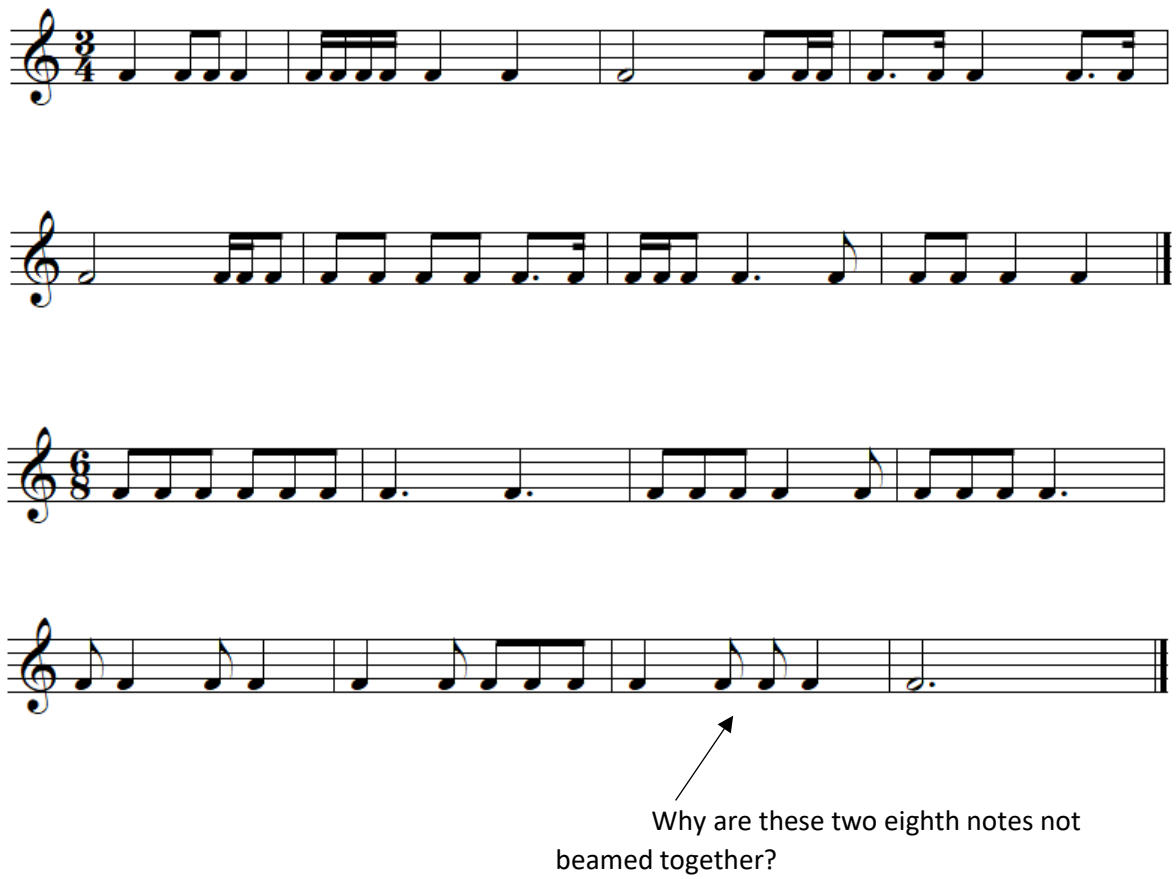