Name: _____ **Assignment 6-1**

1) Draw the Cycle of Fourths and give both major and relative minor keys. Put majors on the outside in CAPITAL letters and minors on the inside in lower-case letters. Show both enharmonic keys for the 5, 6, and 7 o'clock positions (the bottom of the cycle will look crowded).

2) Describe how you find the relative minor of a major key.

_____

_____

3)

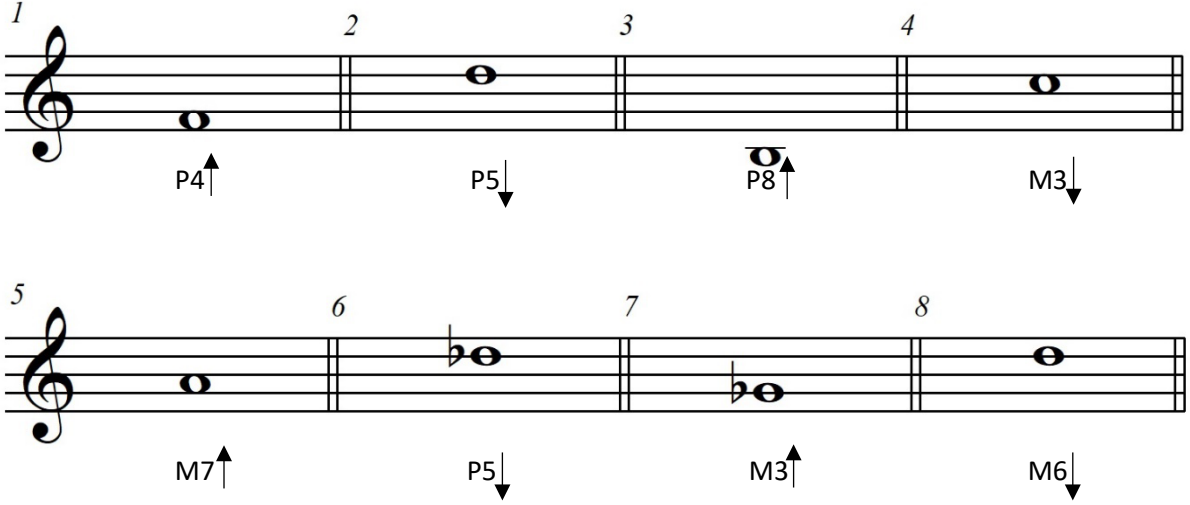

Write the following intervals.

4) Draw a bass clef on each of the staves below and then write the scales using accidentals instead of key signatures.

B Major (ascending)

a natural minor (descending)

c# natural minor (ascending)

A♭ Major (descending)

b♭ natural minor (ascending)

e natural minor (descending)